Graphs of Polynomial Functions

Let n be a nonnegative integer and let a_n, $a_{n-1}, \ldots a_2$, a_1 and a_0 be real numbers with $a_n \neq 0$. The function $f(x) = a_n x^n + a_{n-1} x^{n-1} + \cdots a_2 x^2 + a_1 x^1 + a_0$ is called a polynomial function of x with degree n.

Degree of a Polynomial - the highest exponent in a polynomial function

$f(x) = x^3 - 2x^2 + x + 2$ $\qquad$ $f(x) = -2x^4 + 6x - 1$

Leading Coefficient - the coefficient of the term that contains the polynomial's degree

$f(x) = x^3 - 2x^2 + x + 2$ $\qquad$ $f(x) = -2x^4 + 6x - 1$

<u>Leading Coefficient Test</u>

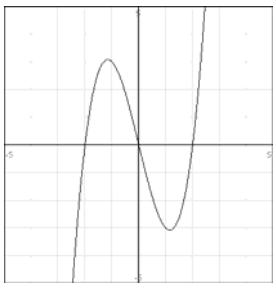

Degree is Odd

Leading Coefficient is Positive

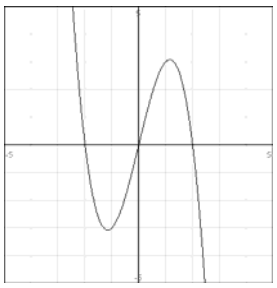

Degree is Odd

Leading Coefficient is Negative

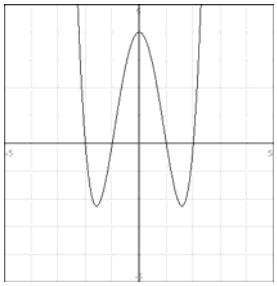

Degree is Even

Leading Coefficient is Positive

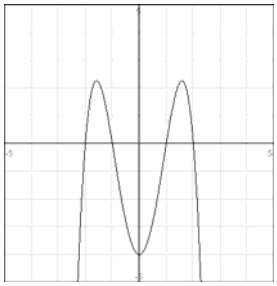

Degree is Even

Leading Coefficient is Negative

Zeros of Polynomial Functions

The zero of a polynomial function is the value of x for which $f(x)=0$.

1. Use the Leading Coefficient Test to determine the right hand and left hand behavior of the graph of the polynomial function.

a) $f(x)=\frac{1}{2}x^3+x+1$

b) $f(x)=-3x^5-2x^2+1$

c) $f(x)=\frac{3x^4-2x+1}{2}$

d) $f(x)=-\frac{1}{2}\left(5x^4-2x^3+x^2+5\right)$

2. Find all the real zeros of the polynomial function.

a) $f(x) = 16 - x^2$

b) $f(x) = x^2 - 8x + 16$

c) $f(x) = 3x^4 + 24x^2 - 60$

d) $f(x) = x^3 + x^2 - 30x$

e) $f(x) = 10x^2 + x - 2$

3. Find a polynomial function that has the given zeros.

a) $-10,\ 8$

b) $0,\ 2,\ 3$

c) $-4,\ 2,\ -\sqrt{3},\ \sqrt{3}$

d) $1,\ 2-\sqrt{3},\ 2+\sqrt{3}$